NAME_____

Module 10 **Coordinate Geometry and Spatial Visualization**
Lesson 5 **Building Models**

Additional Practice 10.5

Draw a net for the solid.

1.

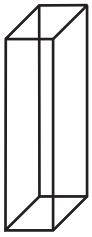

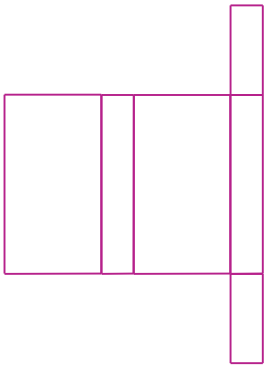

2.

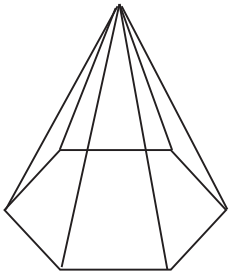

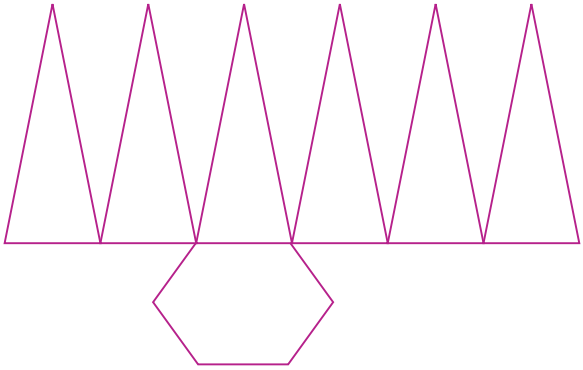

Draw the top, front, right, and left views.

3.

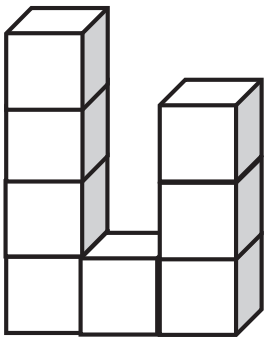

Top:

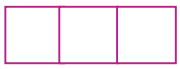

Front:

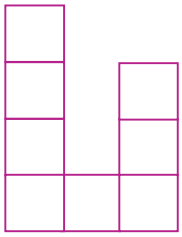

Left:

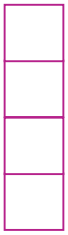

Right:

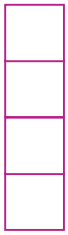

© 2006 BestQuest

4.

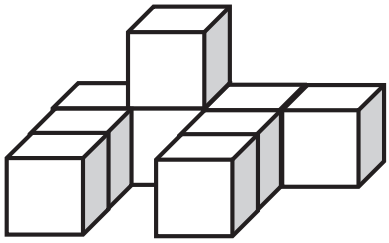

Top:

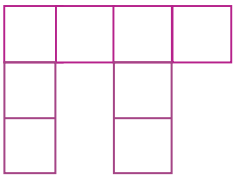

Right:

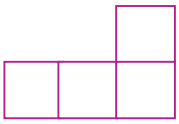

Front:

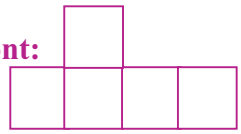

Left:

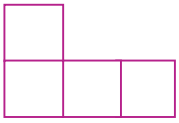

Draw the top, front, and right views.

5.

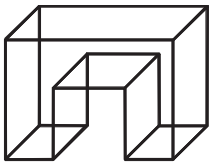

Top:

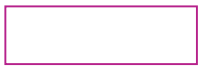

Front:

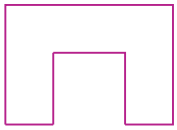

Right:

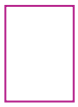

6.

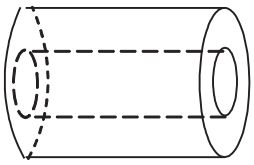

Top:

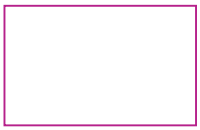

Front:

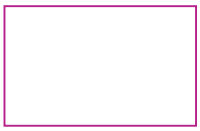

Right:

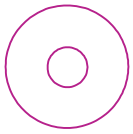

© 2006 BestQuest

7. Name the solid that has these views.

Top View:

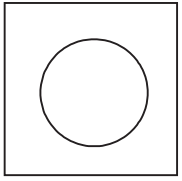

Right View:

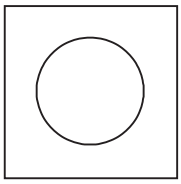

Left View:

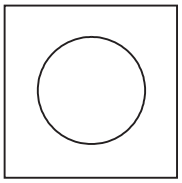

Sphere

8. Name the solid that has these views.

Top View:

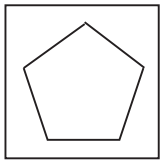

Right View:

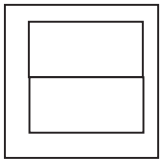

Left View:

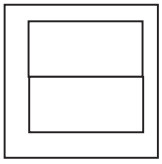

Pentagonal Prism

© 2006 BestQuest