NAME_____

Module 10 **Coordinate Geometry and Spatial Visualization**
Lesson 1 **Points in a Coordinate Plane**

Guided Practice 10.1

Set 1

1

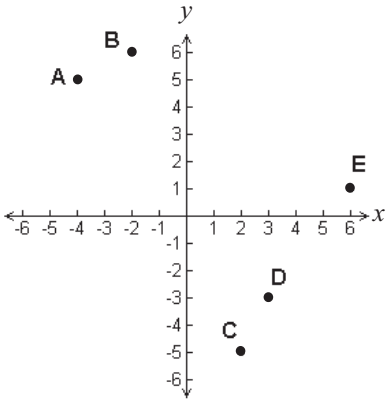

Fill in the missing words to make two true statements.

In a Cartesian coordinate system, the horizontal number line is called the _____ .

The vertical number line is called the _____.

2 Which quadrant contains points *C* and *D*?

3 Write an ordered pair for point *E*.

Set 2

1

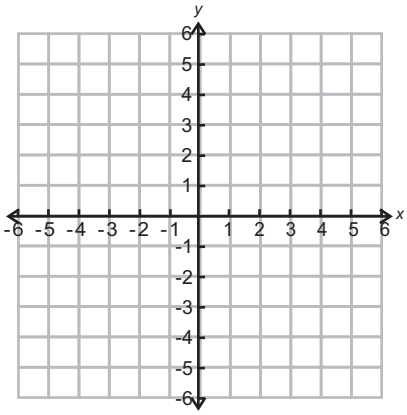

Plot the three points listed in the table.

x	*y*
2	4
-3	5
0	-2

2 Name two points that will be plotted in Quadrant II.

© 2006 BestQuest

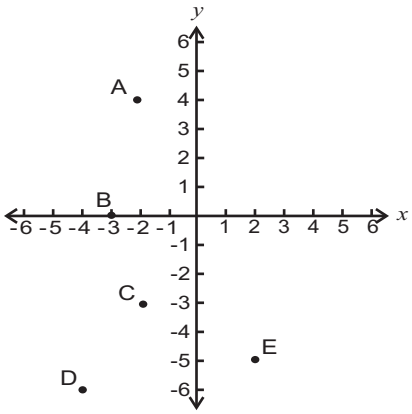

3 Identify all the points that are NOT contained in Quadrant III.

© 2006 BestQuest