NAME_____

Module 10 **Coordinate Geometry and Spatial Visualization**
Lesson 5 **Building Models**

Challenge Problems 10.5

Set 1

1. Pete says that any net made from six squares can be folded into a cube. Do you agree? Explain.

2. How many different nets are there for a cube?

© 2006 BestQuest

Set 2

1. Molly says that the right and left views of a figure are always the same. Do you agree? Explain.

2. Sketch or build a three-dimensional figure with these views.

Top View

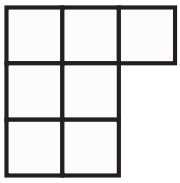

Front View

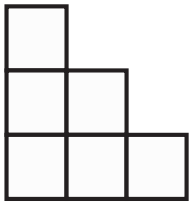

Right View

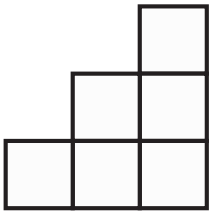

© 2006 BestQuest

Additional Work Area

© 2006 BestQuest